Department of Civil and Environmental Engineering, Fall Semester, 2020

**ENCE 353 Final Exam, Open Notes and Open Book**

Name : _____

**Exam Format and Grading.** This take home final exam is open notes and open book. You need to comply with the university regulations for academic integrity.

Answer Question 1. Then answer **three of the five** remaining questions. Partial credit will be given for partially correct answers, so please show all your working.

**IMPORTANT:** Only the first four questions that you answer will be graded, so please **cross out the two questions you do not want graded** in the table below.

After you have finished working on the exam, look at the bonus problem for additional credit. No partial credit for this part of the exam.

| Question | Points | Score |
|---|---|---|
| 1 | 20 | |
| 2 | 10 | |
| 3 | 10 | |
| 4 | 10 | |
| 5 | 10 | |
| 6 | 10 | |
| Bonus | 3 | |
| Total | 50 | |

**Question 1:**

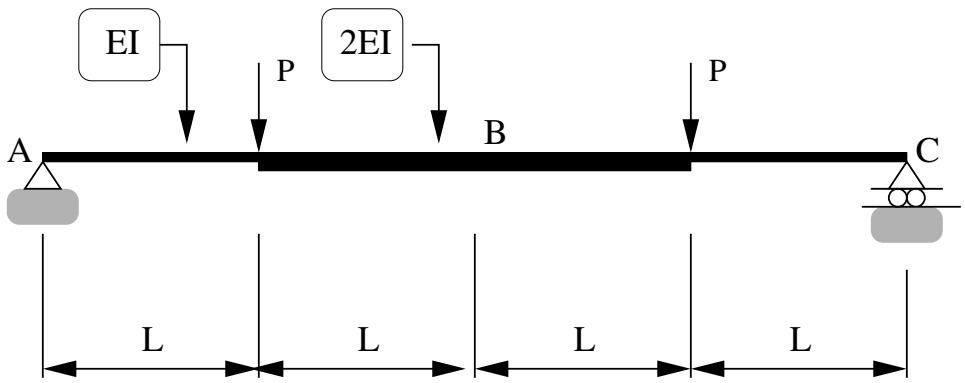

Figure 1: Simple beam structure (symmetric loads P).

**20 points**

**COMPULSORY: Moment-Area, Virtual Forces, Superposition.** Figure 1 is a front elevation view of a simple beam structure carrying two external loads P. The beam has section properties EI near the supports and 2EI in the center section.

**[1a]** (4 pts) Use the method of **MOMENT AREA** to show that the end rotation at A (measured clockwise) is:

$$\theta_A = \frac{PL^2}{EI}. \tag{1}$$

**[1b]** (4 pts) Use the method of **MOMENT AREA** to show that the vertical beam deflection at B is:

$$\triangle_B = \frac{13}{12}\frac{PL^3}{EI}. \tag{2}$$

**[1c]** (4 pts) A function is said to be even if it has the property f(x) = f(-x) (i.e., it is symmetric about the y axis). And a function is said to be odd if it has the property g(x) = - g(-x) (i.e., it is skew-symmetric about the y axis). One example of an even function is cos(x), and one example of an odd function is sin(x).

Using high-school-level calculus (or otherwise), show that:

$$\int_{-h}^{h} f(x)g(x)dx = 0. \tag{3}$$

Please show all of your working.

Figure 2 shows the same beam structure, but now the external loads are rearranged so that one load points down and one load points up.

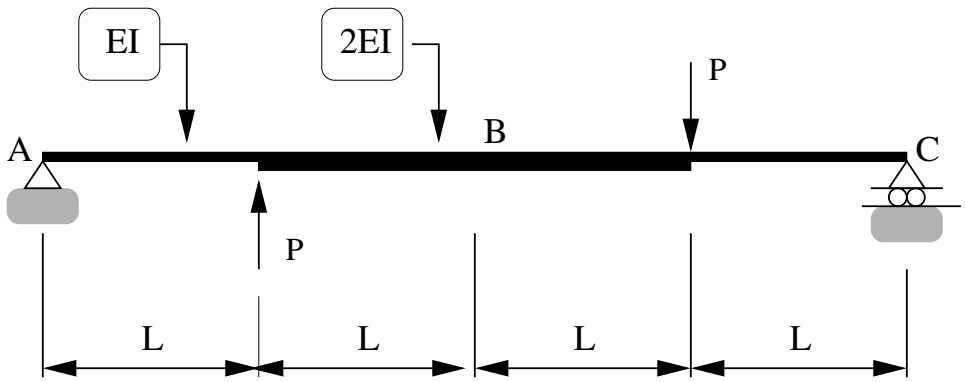


Figure 2: Simple beam structure (skew-symmetric loads P).

**[1d]** (4 pts) Use the method of **VIRTUAL FORCES** and a coordinate system positioned at B to show that the vertical displacement of B is zero, i.e., $\triangle_B = 0$.

Now consider the problem.

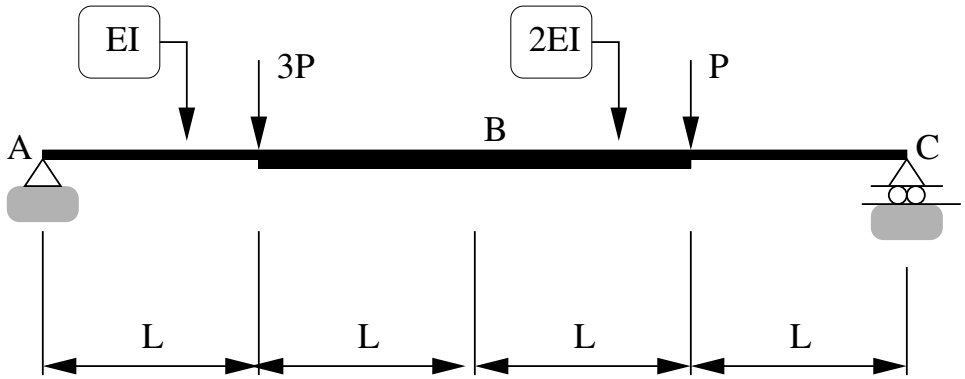


Figure 3: Simple beam structure with external loads 3P and P.

**[1e]** (4 pts) Use your answers from parts [1b] and [1d] to write down an expression for the vertical deflection at B due to the loading pattern shown in Figure 3.

`Note:` You should find this is a one line answer.

**Question 2:**

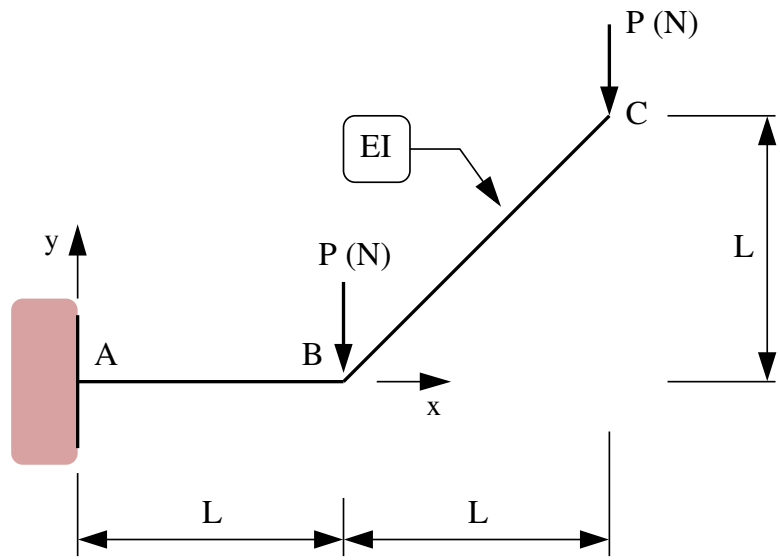

Figure 4: Cantilever beam carrying two applied loads P (N).

**10 points**

**OPTIONAL: Computing Displacements with the Method of Virtual Forces.** Figure 4 is a front elevation view of a bent cantilever beam carrying two external loads P. The flexural stiffness EI is constant along the beam. The axial stiffness EA is very high and, as such, axial displacements can be ignored in the analysis.

**[2a]** (5 pts) Use the method of **VIRTUAL FORCES** to compute the vertical displacement at C.

**[2b]** (5 pts) Use the method of **VIRTUAL FORCES** to compute clockwise rotation of the beam at point C.

**Question 3:**

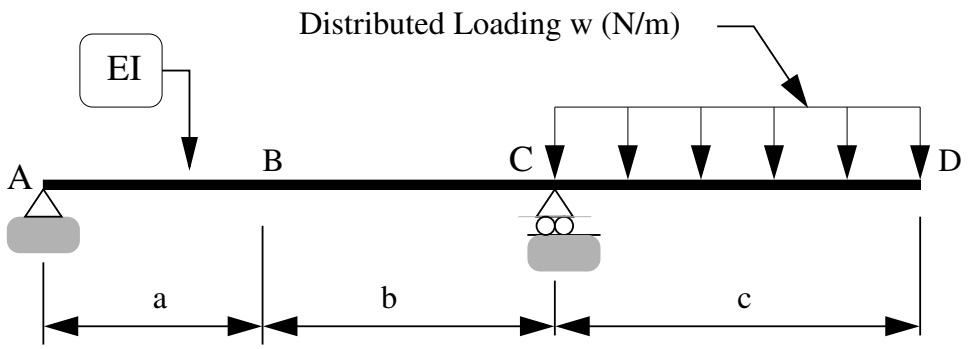

Figure 5: Front elevation view of a simple beam structure.

**10 points**

**OPTIONAL: Structural Analysis with Method of Virtual Displacements.** The cantilevered beam structure shown in Figure 5 supports a uniformly distributed load w (N/m) between points C and D.

**[3a]** (4 pts) Use the method of **VIRTUAL DISPLACEMENTS** to compute formulae for the vertical reactions at A and C. Show all of your working.

**[3b]** (6 pts) Use the method of **VIRTUAL DISPLACEMENTS** to compute a formula for the bending moment at B. Show all of your working.

**Question 4:**

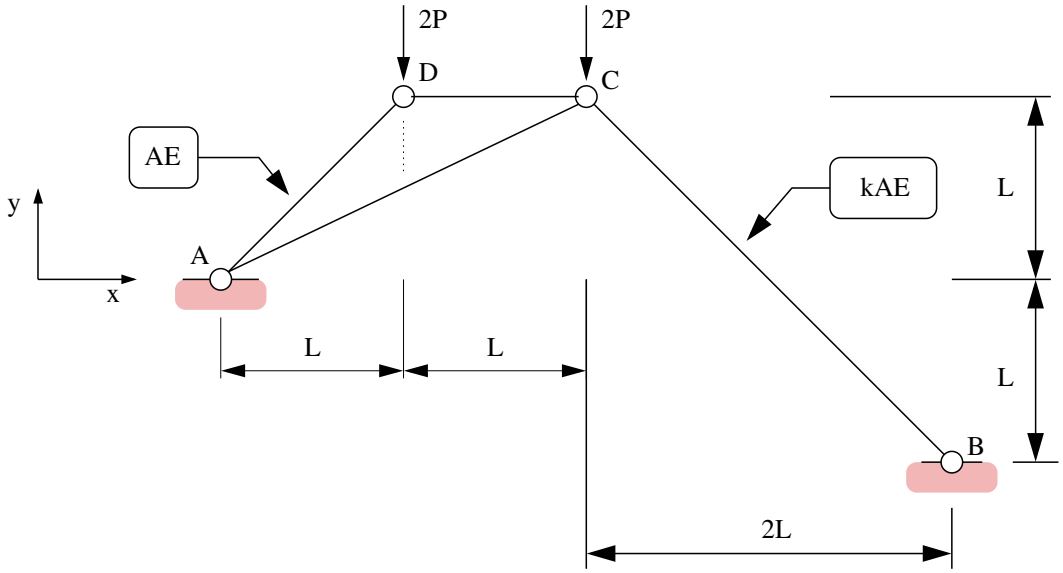

Figure 6: Front elevation view of a simple truss.

**10 points**

**OPTIONAL: Principle of Virtual Work.** Figure 6 is a front elevation view of a simple truss that supports vertical loads at nodes C and D. All of the truss members have cross section properties AE except B-C which has section properties kAE; here k > 0.

**[4a]** (3 pts). Compute the support reactions and distribution of forces throughout the structure.

**[4b]** (7 pts). Use the method of **VIRTUAL FORCES** to show that the total displacement at node C is:

$$\triangle = \frac{PL}{kAE}\left[\frac{8\sqrt{10}}{3}\right]. \tag{4}$$

**Question 5:**

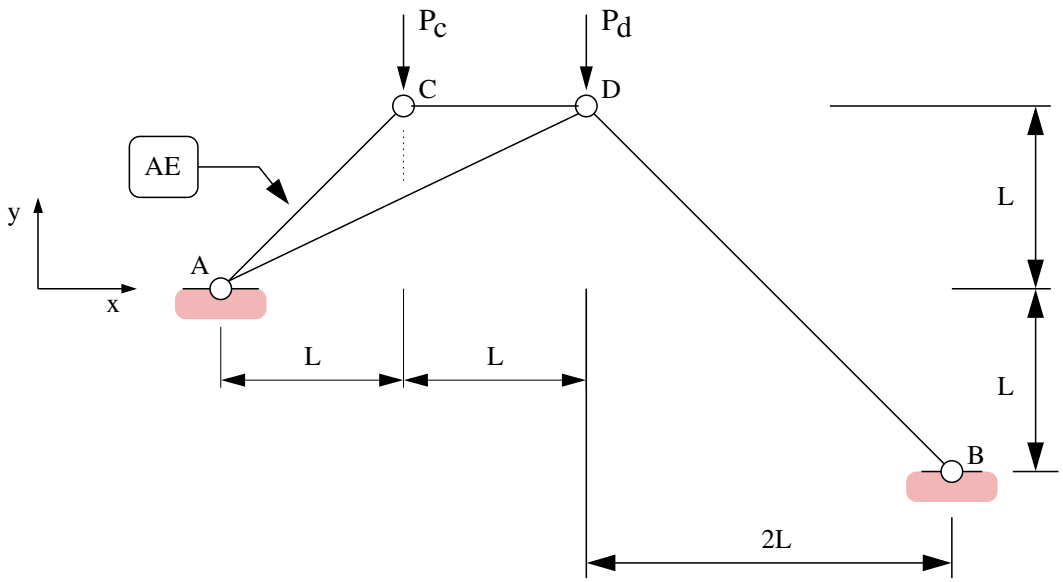

Figure 7: Front elevation view of a simple truss.

**10 points**

**OPTIONAL: Virtual Work and Flexibility Matrices.** Figure 7 is a front elevation view of a simple truss that supports vertical loads $P_c$ and $P_d$ at nodes C and D. All of the truss members have cross section properties AE.

Use the principle of **VIRTUAL FORCES** to compute the two-by-two flexibility matrix connecting vertical displacements at points C and D to applied loads $P_c$ and $P_d$, i.e.,

$$\begin{bmatrix} \triangle_c \\ \triangle_d \end{bmatrix} = \begin{bmatrix} f_{11} & f_{12} \\ f_{21} & f_{22} \end{bmatrix} \begin{bmatrix} P_c \\ P_d \end{bmatrix}. \tag{5}$$

Question 5 continued ...

**Question 6:**

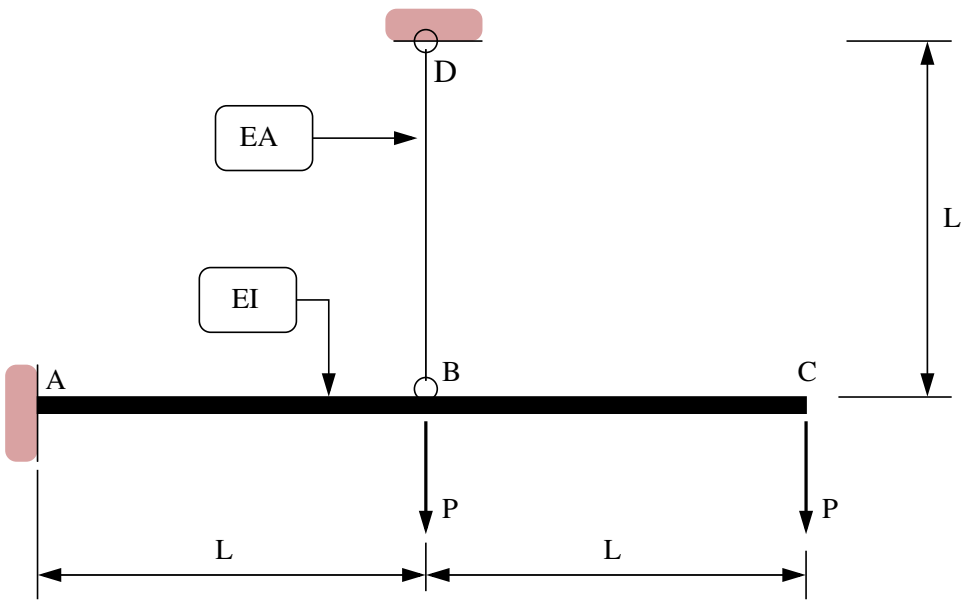

Figure 8: Elevation view of a propped cantilevel beam.

**10 points**

**OPTIONAL: Member forces in a Propped Cantilever.** Figure 8 is an elevation view of a propped cantilever structure that carries external point loads P at points B and C. The cantilever support is fully fixed at point A.

The structural system has constant section properties EI along the beam, and is supported by a truss element having section properties EA.

**[6a]** (1 pt) Compute the degree of indeterminacy for the propped cantilever beam.

**[6b]** (5 pt) Using the method of moment-area, or otherwise, show that the axial force $T$ in the truss element is related to the externally applied loads $P$ by the equation:

$$\frac{7}{6}\frac{PL^3}{EI} = \frac{TL^3}{3EI} + \frac{TL}{EA}. \tag{6}$$

Question 6b continued ...

**[6c]** (4 pt) Explain how the value of bending moment at the cantilever support (i.e., at point A) will change as a function of the problem parameters (i.e., P, T, E, I and A).

**BONUS PROBLEM: 3 points**

**Problem (3 pts):** Suppose that:

$$x^4 + \frac{1}{x^4} = 5. \tag{7}$$

Find the exact values of

$$x^8 + \frac{1}{x^8} \quad \text{and} \quad x^{12} + \frac{1}{x^{12}}. \tag{8}$$

No calculators and no partial credit. Show all of your working!